State Public Service Commissions

State Engineering Services Examinations

Previous years'

Conventional Solved Papers

- BPSC
- MPSC
- JPSC
- Kerala PSC
- RPSC
- GPSC
- UKPSC
- HPSC
- OPSC
- MPPSC
- KPSC

Civil Engineering

Fully Solved with detailed solutions

Also useful for ESE, SSC and other State Engineering Services Examinations

MADE EASY Publications

MADE EASY Publications

Corporate Office: 44-A/4, Kalu Sarai (Near Hauz Khas Metro Station), New Delhi-110016
E-mail: infomep@madeeasy.in
Contact: 9021300500

Visit us at: www.madeeasypublications.org

State PSCs Previous Years' Conventional Solved Papers : Civil Engineering

© Copyright, by MADE EASY Publications.
All rights are reserved. No part of this publication may be reproduced, stored in or introduced into a retrieval system, or transmitted in any form or by any means (electronic, mechanical, photo-copying, recording or otherwise), without the prior written permission of the above mentioned publisher of this book.

First Edition: 2019
Reprint: 2020
Reprint: 2022

Published by: MADE EASY Publications, New Delhi-110016

PREFACE

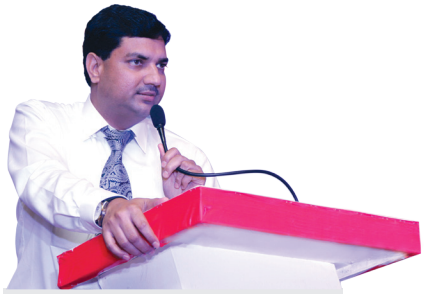

B. Singh (Ex. IES)

For each and every aspirant in the preparation for any competitive exam, consolidating what is learnt and to get the flavour & feel of actual exam are among the top list of desiderata. With the students' expression of interest for a book to prepare effectively for State Level exams , this conventional book is debut of MADE EASY in exclusive State Level Services study material which will definitely fulfil all the requirements of aspirants.

This book covers conventional questions from various papers of 11 different PSCs across the country (BPSC, RPSC, OPSC, MPSC, GPSC, MPPSC, JPSC, UKPSC, KPSC, Kerala PSC and HPSC); which will certainly be a path for students to achieve their goal.

Reasonable efforts are been taken to make sure that answers are framed and transcribed accurately. With key formulae, relevant theory and graphical/pictorial representations this book will not only give questions of various PSCs over the years but also will equip students with concepts, knowledge and understanding of the subject. I hope this book will prove to be an efficient tool to prepare for subjective exams of different PSCs. This book will also come handy for ESE Mains and SSC conventional exams.

It is impossible to acknowledge all the individuals who helped us, but would like to sincerely thank all authors, editors and reviewers for putting their painstaking efforts to publish this book.

B. Singh (Ex. IES)
Chairman and Managing Director
MADE EASY Group

Contents

Sl.	Subject	Page No.
1.	Bihar Public Service Commission, Examination 2012, Paper-V	1-20
2.	Bihar Public Service Commission, Examination 2012, Paper-VI	21-41
3.	Rajasthan Public Service Commission, Examination 2013, Paper-I	42-65
4.	Rajasthan Public Service Commission, Examination 2013, Paper-II	66-82
5.	Odisha Public Service Commission, Examination 2017, Paper-I	83-120
6.	Odisha Public Service Commission, Examination 2017, Paper-II	121-142
7.	Maharashtra Public Service Commission, Examination 2013, Paper-I	143-192
8.	Maharashtra Public Service Commission, Examination 2013, Paper-II	193-221
9.	Maharashtra Public Service Commission, Examination 2013, Paper-III	222-263
10.	Gujarat Public Service Commission, Examination 2018, Paper-I	264-284
11.	Gujarat Public Service Commission, Examination 2018, Paper-II	285-303
12.	Gujarat Public Service Commission, Examination 2018, Paper-III	304-324
13.	Madhya Pradesh Public Service Commission, Examination 2017, Paper-I	325-348
14.	Madhya Pradesh Public Service Commission, Examination 2017 Paper-II	349-372
15.	Jharkhand Public Service Commission, Examination 2013	373-392
16.	Uttarakhand Public Service Commission, Examination 2015, Main Paper	393-419
17.	Karnataka Public Service Commission, Examination 2014, Paper-I	420-440
18.	Karnataka Public Service Commission, Examination 2014, Paper-II	441-453
19.	Kerala Public Service Commission, Examination 2012, Paper-I	454-478
20.	Kerala Public Service Commission, Examination 2012, Paper-II	479-507
21.	Haryana Public Service Commission, Examination 2014, Main Paper	508-528

■■■■

BPSC 2012

Bihar Public Service Commission

Assistant Engineer

Exam held in 2012 | **Paper-V (Section-II)**

1. (a) Two-plate load tests with square plates were performed on a soil deposit. For 30 mm settlement, the loads obtained are as follows:

Width of square plate(in mm)	Load(in kN)
300	38.2
600	118.5

Determine the width of square footing which would carry a net load of 1500 kN for a limiting settlement of 30 mm.

[10 Marks]

Sol: Given,

Width of square plate(in mm)	Load(in kN)
300	38.2
600	118.5

Settlement recorded = 30 mm

As per Housel's equation,

We know that $Q = A_p \cdot m + P_p \times n$

where, Q = Load applied on given plate

A_p = Contact area of plate

P_p = Perimeter of plate

m = a constant corresponding to the bearing pressure

n = another constant corresponding to perimeter shear

Hence, for the two plate load test, we may write

$$Q_1 = A_{p1}m + P_{p1}m$$

$$A_{p1} = (0.3)^2 m^2 = 0.09\ m^2,\ P_{p1} = 4 \times 0.3 = 1.2\ m$$

$$38.2 = 0.09\ m + 1.2\ n \quad ...(1)$$

$$A_{p2} = (0.6)^2 m^2 = 0.36\ m^2,\ P_{p2} = 4 \times 0.6 = 2.4\ m$$

$$118.5 = 0.36\ m + 2.4\ n \quad ...(2)$$

Operating equation (2) – equation (1) × (4)

$$118.5 - 4 \times (38.2) = 2.4n - 4.8n$$

$$-34.3 = -2.4n$$

$$n = 14.29$$

Put the value of n in eq. (1)

$$38.2 = 0.09 \times m + 1.2 \times 14.29$$

$$m = 233.91$$

For prototype foundation, we may write

$$Q_f = 233.91 A_f + 14.29\ P_f$$

Let size of footing, be $(B \times B)$,

$$A_f = B^2,\ P_f = 4B,\ Q_f = 1500 \text{ kN}$$

$$1500 = 233.91B^2 + 14.29 \times 4B$$

$$233.41B^2 + 57.16B - 1500 = 0$$

$$B = 2.41 \text{ m} \simeq 2.4 \text{ m}$$

$\therefore$ The size of footing $= 2.4 \text{ m} \times 2.4 \text{ m}$

1.

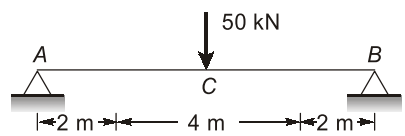

Fig. 1

(b) For the simply-supported beam shown in figure 1, determine the deflection at centre point C and slopes at ends *A* and *B*. [$E = 2.05 \times 10^5$ N/mm^2 and $I = 80 \times 10^6$ mm^4]

[10 Marks]

Sol: Given, SSB

$$E = 2.05 \times 10^5 \text{ N/mm}^2$$

$$I = 80 \times 10^6 \text{ mm}^4$$

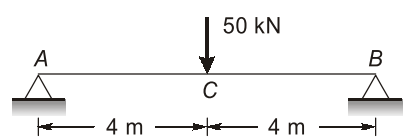

To find deflection at centre point C, and slope at point *A* and *B*,
Let us find it by using moment area method.

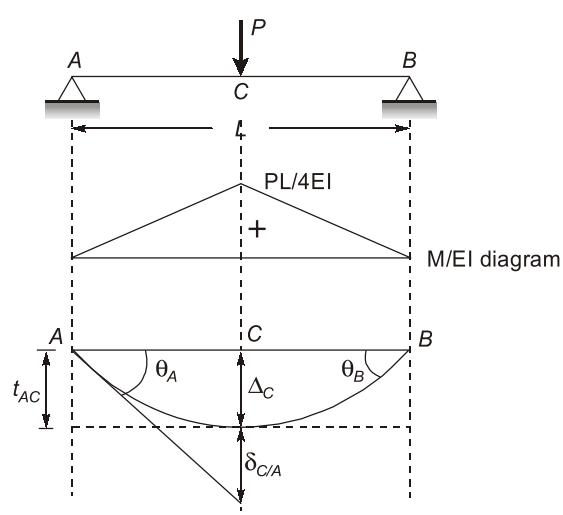

At *C*, slope will be zero,

i.e. $\theta_C = 0$

So, considering part *AC* only,

For slope at *A*,

Change of slope from *A* to *C* = Area of M/EI diagram between *A* and *C*

$$\theta_C - \theta_A = \frac{1}{2} \times \frac{L}{2} \times \frac{PL}{4EI}$$

$$\theta_A = \frac{-PL^2}{16EI}$$

$$\theta_A = \frac{PL^2}{16EI} \circlearrowright$$

By symmetry

$$\theta_B = \frac{PL^2}{16EI} \circlearrowleft$$

Deflection at C,

$\Delta_C = t_{AC}$ = moment of area of M/EI diagram between A and C taken about A.

$$\Delta_C = \left(\frac{1}{2}\times\frac{L}{2}\times\frac{PL}{4EI}\times\frac{2(L/2)}{3}\right) = \frac{PL^3}{48EI}$$

$\therefore$ Deflection at $C = \dfrac{PL^3}{48EI}$ ($\downarrow$ ward)

Given,

$P = 50$ kN

$E = 2.05 \times 10^5$ N/mm^2

$I = 80 \times 10^6$ mm^4

$$EI = 1.64 \times 10^{13}\ \text{Nmm}^2 = 1.64\times\frac{10^{13}\times10^{-6}}{10^3}\ \text{kNm}^2 = 1.64 \times 10^4\ \text{kNm}^2$$

Now,

$$\theta_A = \frac{PL^2}{16EI} = \frac{50\text{kN}\times(8)^2\ \text{m}^2}{16\times1.64\times10^4\ \text{kNm}^2}$$

$$\theta_A = 0.01219\ \text{radian} \circlearrowright$$

$$\theta_B = 0.01219\ \text{radian} \circlearrowleft$$

$$\Delta_C = \frac{PL^3}{48EI} = \frac{50\text{kN}\times(8)^2\times\text{m}^2}{48\times1.64\times10^4\ \text{kNm}^2} = 0.03252\ \text{m}$$

$$\Delta_C = 0.03252\ \text{m} \downarrow \text{Ward}$$

1. (c) A post-tensioned beam, 200 mm × 300 mm, prestressed with tendon 520 mm^2 area stretched to a stress of 1000 N/mm^2. The tendon passes through a hole 50 mm wide and 75 mm deep left in the beam, having the centre of the hole at 75 mm from the bottom. The loss at the time of prestressing is 5%. Find the stresses in concrete immediately after prestressing.

[10 Marks]

Sol: Given:

Post tensioned beam (c/s) – (200 mm × 300 mm)

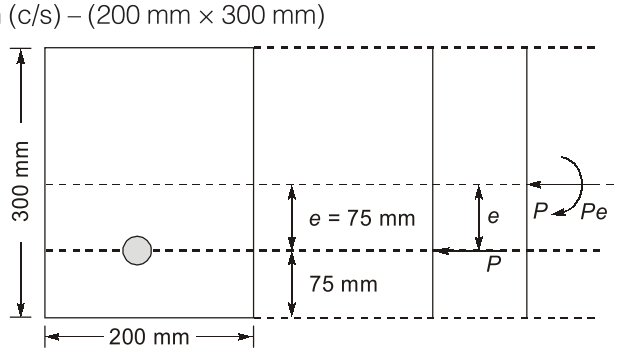

Cross section area of tendon = 520 mm^2

Initial stress = 1000 N/mm^2

Initial prestressing force,

$$P = 520 \times \frac{1000}{1000} \text{kN} = 520 \text{ kN}$$

$$\text{Loss of prestress} = 5\%,\ k = \left(1 - \frac{P_L\%}{100}\right) = \left(1 - \frac{5}{100}\right) = 0.95$$

Eccentricity of prestressing force = 75 mm

Stresses in concrete just after (immediately after) prestressing,

i.e. At transfer stage,

No losses is considered here,

At ends,

$$f_{t/b} = \frac{P}{A} \mp \frac{Pe}{I} y_{t/b}$$

$$f_{t/b} = \frac{P}{A} - \frac{Pe}{I} y_t$$

$$f_t = \frac{520 \times 10^3}{(200 \times 300)} - \frac{520 \times 10^3 \times 75}{\frac{200 \times (300)^3}{12}} \times 150$$

$$f_t = -4.33 \text{ N/mm}^2$$

$$f_b = \frac{P}{A} + \frac{Pe}{I} y_b$$

$$= \frac{520 \times 10^3}{200 \times 300} + \frac{520 \times 10^3 \times 75}{\frac{200 \times (300)^3}{12}} \times 150$$

$$f_b = 21.67 \text{ N/mm}^2$$

SECTION - A

2.

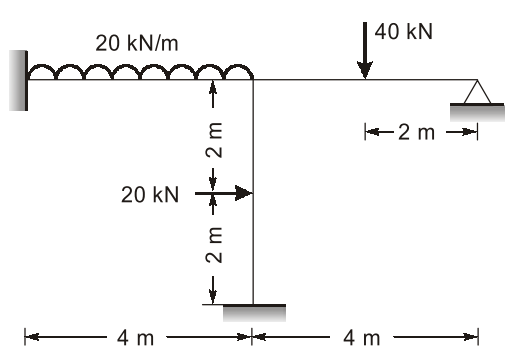

Fig. 2

(a) Analyze the frame shown in fig. 2 and draw the BM and SF diagram. [*EI* is constant for all the members].

[10 Marks]

Sol:

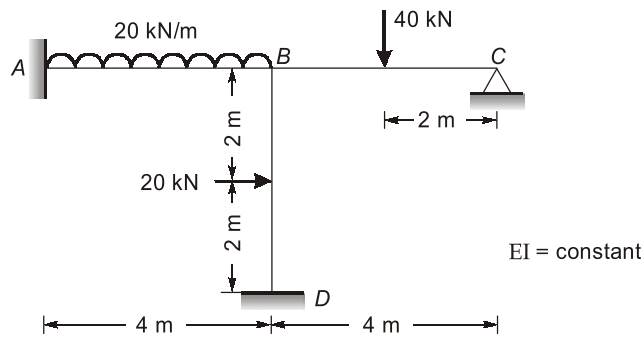

Let us do it, by using slope deflection method,

Unknown joint displacements,

$$(\theta_B, \theta_C)$$

If we use modified slope deflection equation for span BC, then there is no need to consider θ_C, hence unknown reduces to only θ_B.

Hence, joint equilibrium equations required is:

$$M_{BA} + M_{BC} + M_{BD} = 0 \quad ...(1)$$

Fixed end moments:

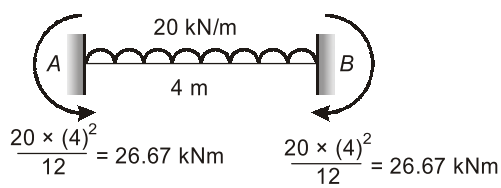

Span *AB*

$M_{FAB} = -26.67$ kNm

$M_{FBA} = 26.67$ kNm

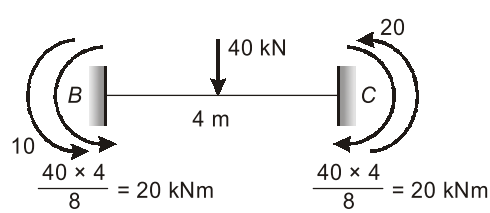

Span *BC*

$M_{FBC} = -20$ kNm

$M_{FCB} = 20$ kNm

$\bar{M}_{FBC} = -20 - 10 = -30$ kNm

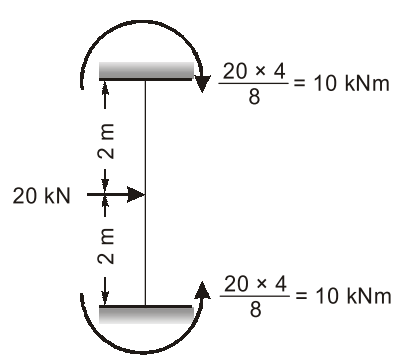

Span *BD*

$$M_{FBD} = 10 \text{ kNm}$$
$$M_{FDB} = -10 \text{ kNm}$$

Now, using slope deflection eq.

Span *AB*,
$$M_{AB} = M_{FAB} + \frac{2EI}{L}\left(2\theta_A + \theta_B - \frac{3\Delta}{L}\right) \qquad \{\theta_A = 0, \Delta = 0\}$$
$$= -26.67 + \frac{2EI}{4}\theta_B = -26.67 + 0.5EI\theta_B \qquad \text{...(A)}$$
$$M_{BA} = M_{FBA} + \frac{2EI}{L}\left(2\theta_B + \theta_A - \frac{3\Delta}{L}\right)$$
$$= 26.67 + \frac{2EI}{L}2\theta_B = 26.67 + EI\theta_B \qquad \text{...(B)}$$

Span *BC*,
$$M_{BC} = \bar{M}_{FBC} + \frac{3EI}{L}\left(\theta_B - \frac{\Delta}{L}\right)$$
$$= -30 + \frac{3EI}{4}\theta_B \qquad \text{...(C)}$$

Span *BD*,
$$M_{BD} = M_{FBD} + \frac{2EI}{L}\left(2\theta_B + \theta_D - \frac{3\Delta}{L}\right) \qquad \{\theta_D = 0, \Delta = 0\}$$
$$= 10 + \frac{2EI}{4}2\theta_B = 10 + EI\theta_B \qquad \text{...(D)}$$
$$M_{DB} = M_{FDB} + \frac{2EI}{L}\left(2\theta_D + \theta_B - \frac{3\Delta}{L}\right)$$
$$= -10 + \frac{2EI}{4}2\theta_B = -10 + 0.5EI\theta_B \qquad \text{...(E)}$$

Now, using eq. (1)
$$M_{BA} + M_{BC} + M_{BD} = 0$$
$$26.67 + EI\theta_B + \left(-30 + \frac{3EI}{4}\theta_B + 10 + EI\theta_B\right) = 0$$
$$2.75EI\theta_B + 6.67 = 0$$
$$EI\theta_B = \frac{-6.67}{2.75} = -2.425$$

Now,
$$M_{AB} = -26.67 + 0.5 \times (-2.425) = -27.88 \text{ kNm}$$
$$M_{BA} = 26.67 - 2.425 = 24.245 \text{ kNm}$$
$$M_{BC} = -30 + 0.75 \times (-2.425) = -31.818 \text{ kNm} \simeq -32 \text{ kNm}$$
$$M_{BD} = 10 - 2.425 = 7.575$$
$$M_{DB} = -10 + 0.5 \times (-2.425) = -11.212 \text{ kNm}$$

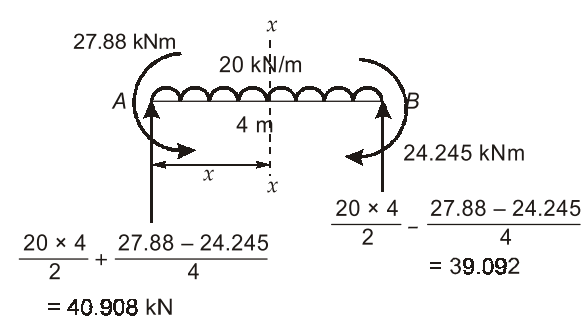

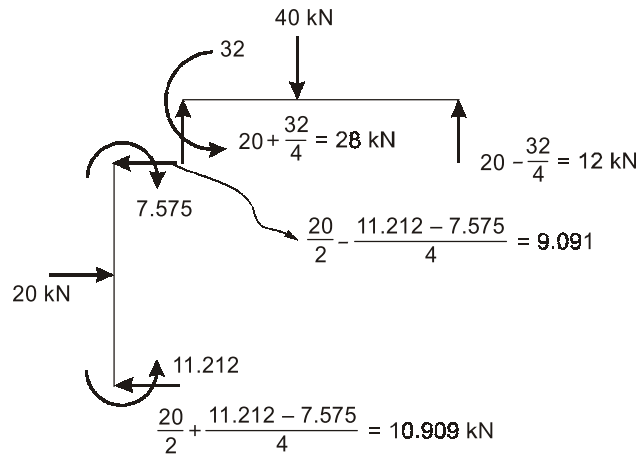

$$SF_{xx} = 0$$
$$40.908 - 20x = 0$$

$$x = \frac{40.908}{20} = 2.045 \text{ m}$$

$$M^{max} = -27.88 + 40.908 \times 2.045 - \frac{20 \times (2.045)^2}{2} = 13.956 \text{ kNm}$$

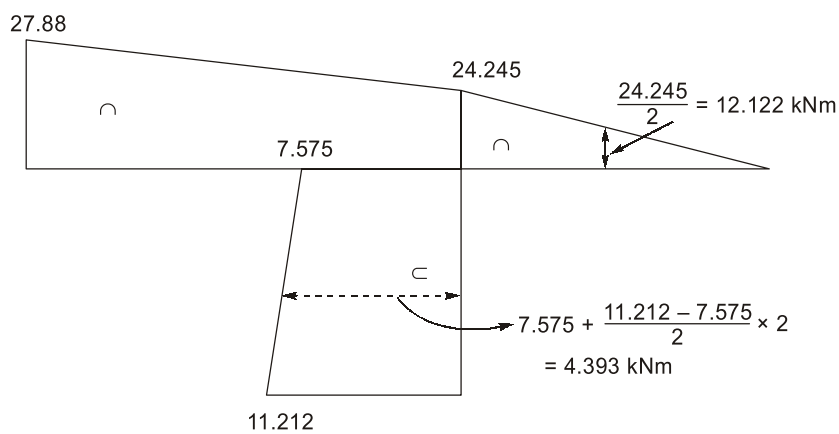

End moment diagram:

Free moment diagram:

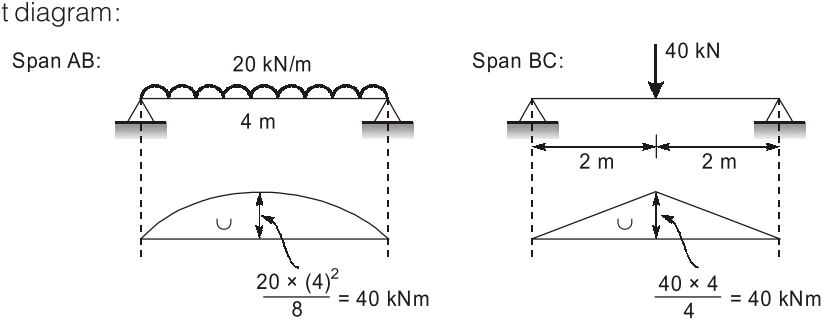

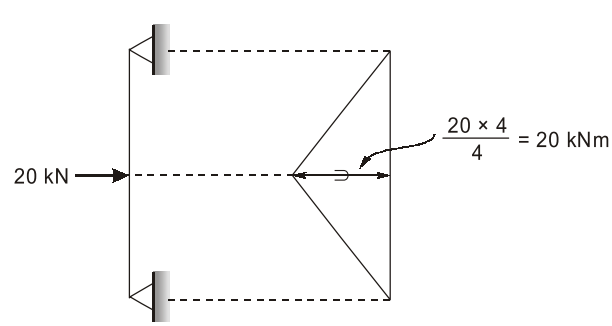

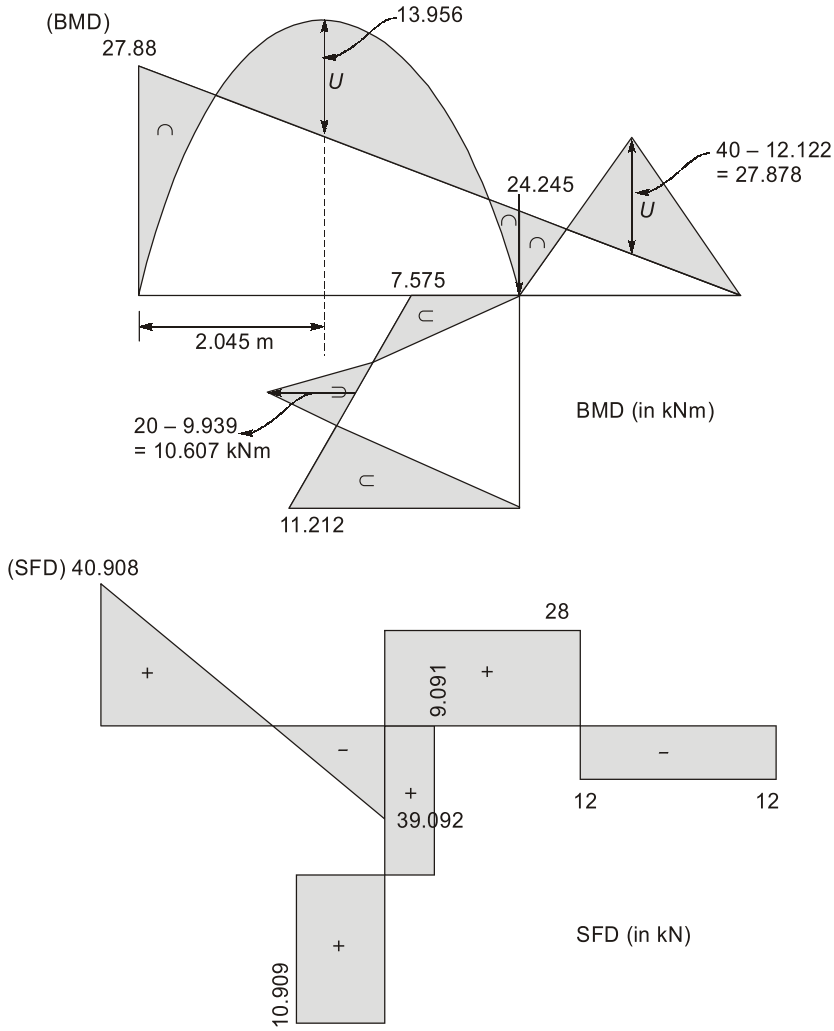

2. (b) A uniformly distributed load of 20 kN/m covering a length of 3 m crosses a girder of span 10 m. Find the maximum shear force and bending moment at a section 4 m from left-hand support.

[10 Marks]

Sol:

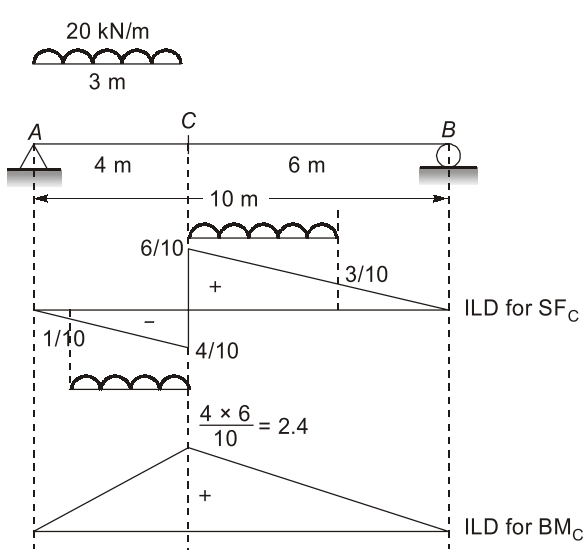

for maximum +ve *SF* at *C*,

Tail of udl is placed just to the right of *C*.

$$\text{Maximum +ve } SF = \text{Load intensity} \times \text{area under udl}$$

$$= 20 \times \frac{1}{2}\left(\frac{6}{10} + \frac{3}{10}\right) \times 3 = 27 \text{ kN}$$

For maximum –ve SF at *C*,

Head of udl is placed just to the left of *C*

$$\text{maximum –ve } SF = \text{Loading intensity} \times \text{area under udl}$$

$$= -20\left(\frac{1}{2}\left(\frac{4}{10} + \frac{1}{10}\right) \times 3\right) = -15 \text{ kN}$$

For maximum B.M. at *C*, udl should be placed so that the section divides the udl in the same ratio as it divides the span.

$$\frac{\alpha}{3-\alpha} = \frac{4}{6}$$

$$6\alpha = 12 - 4\alpha$$

$$10\alpha = 12$$

$$\alpha = 1.2 \text{ m}$$

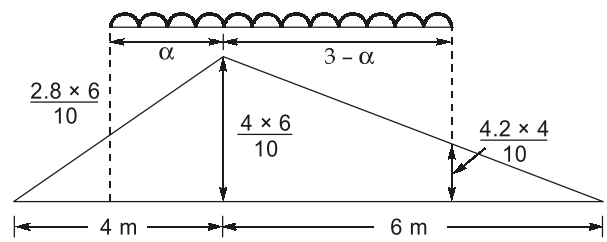

Maximum B.M. at C, M^{max} = Loading intensity × Area under udl.

$$= 20 \times \left[\frac{1}{2}\left(\frac{2.8 \times 6}{10} + \frac{4 \times 6}{10}\right) \times 1.2\right] + 20\left[\frac{1}{2}\left(\frac{4 \times 6}{10} + \frac{4.2 \times 4}{10}\right) \times 1.8\right]$$

$$= 122.4 \text{ kNm}$$

3. (a) **Design a lap joint to connect two plates of size 250 mm × 12 mm to mobilize full-plate tensile strength. The permissible tensile stress in plate is 225 N/mm² and permissible shear stress in weld is 180 N/mm². The size of weld is limited to 8 mm. Draw the details.**

[10 Marks]

Sol: Given, size of plates = (250 mm × 12 mm)

Permissible tensile stress of plate = 225 N/mm²

Permissible shear stress of weld = 180 N/mm²

size of weld = 8 mm

Assuming welding is done on all sides

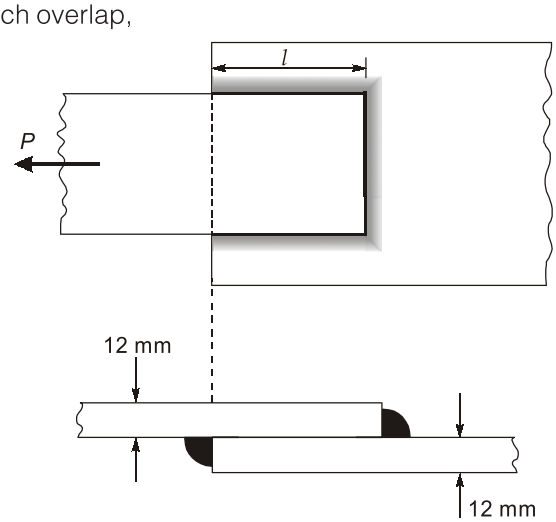

Let *l* be the length of each overlap,

Tensile strength of plate for full strength

$$T_{dg} = \text{(Permissible tensile stress)} \times \text{Area of plate}$$
$$= 225 \times (250 \times 12)\ 10^{-3} = 675 \text{ kN}$$

For full mobilization of strength,

$$\text{strength of weld} = T_{dg}$$

$$\text{(Permissible shear stress)} \times (L_{eff} \times t_t) = 675 \times 10^3 \text{ N}$$

$$t_t = \text{throat thickness} = 0.7S$$
$$= 0.7 \times 8 = 5.6 \text{ mm}$$

Now, $180 \times (2l + 2 \times 250) \times 5.6 = 675 \times 10^3$

$$l = 84.82 \simeq 85 \text{ mm}$$

$$\text{Overlap, } l = 85 \text{ mm} \not< (4t \text{ or } 40 \text{ mm})_{max}$$
$$= (4 \times 12 \text{ or } 40 \text{ mm})_{max} = 48 \text{ mm (OK)}$$

Thus, provide 8 mm size fillet weld of length (2 × 85 + 500)

= 670 mm all round the joint to develop the full strength.

3.

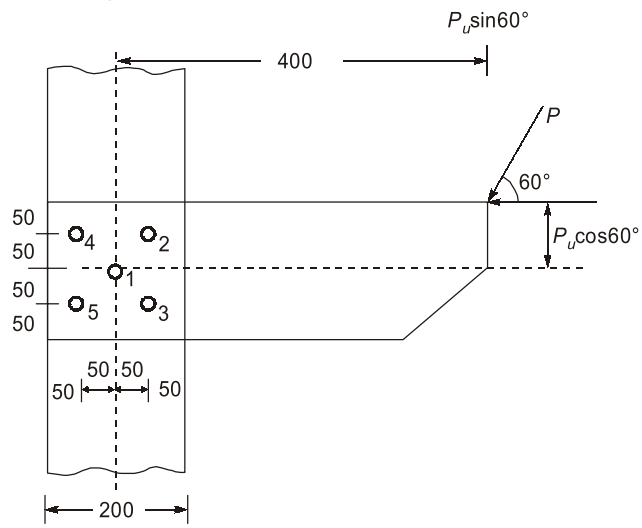

(b) Find the maximum load (P) shown in fig. 3 for 20 mm diameter bolts connecting 10 mm thick bracket plate for nonslip joint having bolt capacity of 52.5 kN.

[10 Marks]

Sol:

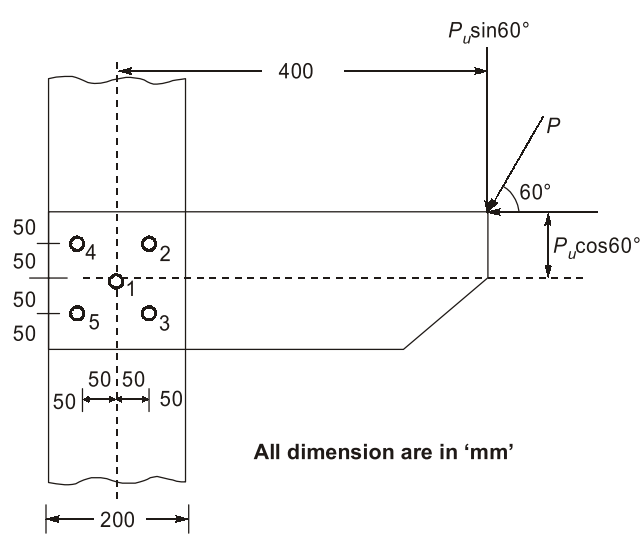

Given, diameter of bolt = 20 mm

Thickness of bracket plate = 10 mm

Bolt capacity or strength of bolt, V_{db} = 52.5 kN

Let P_u be the ultimate load (in kN)

Bolt '3' is critical bolt,

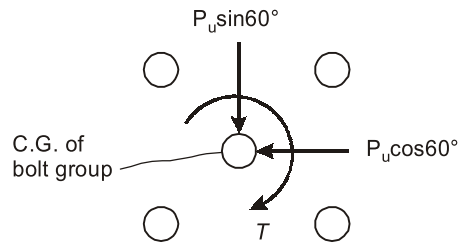

Torsional moment on the weld group

$$T = -P_u \cos 60° \times 0.100 + P_u \sin 60 \times 0.400 = 0.2964\ P_4 \text{ kNm}$$

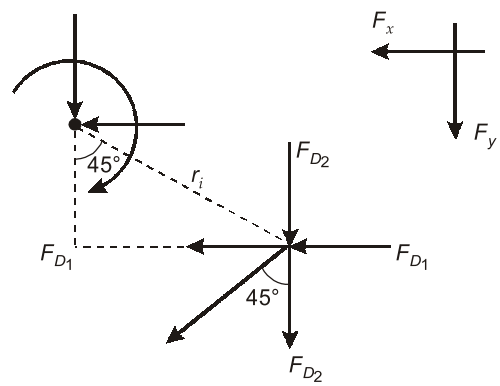

$$F_{D_1} = \frac{P_u \cos 60°}{5} = 0.1\ P_u$$

$$F_{D_2} = \frac{P_u \sin 60°}{5} = 0.173\ P_u$$

$$r_i = \sqrt{(50)^2 + (50)^2} = 50\sqrt{2} \text{ mm}$$

$$\sum r_i^2 = 4\left[(50\sqrt{2})^2\right] = 20000 \text{ mm}^2$$

Now, F_t = torsional shear force in the bolt

$$= \frac{Tr_i}{\Sigma r_i^2} = \frac{0.2964 P_4 \times 10^6 \text{ N-mm} \times 50\sqrt{2} \text{ mm}}{20000}$$

$$= 1047.932\ P_u\ N = 1.047\ P_u (\text{kN})$$

Direct shear force in the bolt

$$F_{D1} = 0.1 P_u \text{ kN};\ F_{D2} = 0.173\ P_u \text{ kN}$$

$$F_x = F_{D2} + F_t \sin 45°$$

$$= 0.173 P_u + 1.047 P_u \times \frac{1}{\sqrt{2}} = 0.914 P_u$$

$$F_y = F_{D1} + F_t \cos 45°$$

$$= 0.1 P_4 + 1.047 P_u \times \frac{1}{\sqrt{2}} = 0.84 P_u$$

Resultant stress on the weld

$$F_r = \sqrt{F_x^2 + F_y^2} = \sqrt{(0.914 P_u)^2 + (0.84 P_u)^2} = 1.241 P_4$$

for safety

$$F_r \le V_{db}$$
$$1.241 P_u \le 52.5$$
$$P_u \le 42.3 \text{ kN}$$
$$P_u = 42.3 \text{ kN}$$

Maximum load that can be carried by the plate = 42.3 kN

Section - B

4. (a) Design a singly-reinforced rectangular beam of clear span 7.5 m, simply supported on walls of 350 mm width in flexure. The beam is subjected to 35 kN/m including its self-weight. Assume the width of the beam as 350 mm. [Use M-25 and Fe-415.]

[10 Marks]

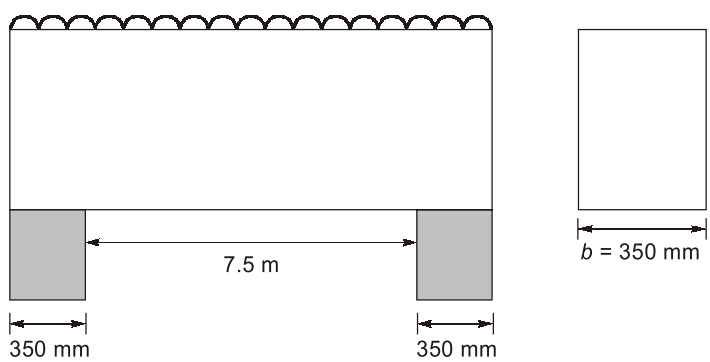

Sol: Design of singly reinforced rectangular beam:

Given,
SSB of clear span = 7.5 m
Supports wall width = 350 mm
Width of beam = 350 mm
Load on the beam = 35 kN/m (including self weight)
M25, Fe415

Effective span of beam

$$l_{eff} = (7.5 + 0.35) = 7.85 \text{ m}$$

Factored load on the beam

$$w_u = 1.5 \times 35 = 52.5 \text{ kN/m}$$

factored bending moment,

$$M_u = \frac{w_u l_{eff}^2}{8} = \frac{52.5 \times (7.85)^2}{8} = 404.4 \text{ kNm}$$

Depth required for balanced section,

$$d = \sqrt{\frac{(BM_u)}{Q.b.}}$$ for Fe415, $Q = 0.138 f_{ck}$

$$d = \sqrt{\frac{404.4 \times 10^6}{0.138 \times 25 \times 350}} = 578.71 \text{ mm}$$

Provide, d = 650 mm
Effective cover = 50 mm
Overall depth = 700 mm
b = 350 mm

Since, provided depth is higher than that required for balanced section, hence section must be under reinforced.

$$A_{st} = \frac{0.5 f_{ck} bd}{f_y}\left(1-\sqrt{1-\frac{4.6BM_u}{f_{ck}bd^2}}\right)$$

$$= \frac{0.5\times25\times350\times650}{415}\left(1-\sqrt{1-\frac{4.6\times404.4\times10^6}{25\times350\times650^2}}\right) = 2022.52 \text{ mm}^2$$

$$A_{st}^{min} = \left(\frac{0.85}{f_y}\right)\times bd = \frac{0.85}{415}\times350\times650 = 465.96 \text{ mm}^2$$

$$A_{st}^{max} = \frac{4}{100}\times bD = \frac{4}{100}\times350\times700 = 9800 \text{ mm}^2$$

$$\text{Provide 4-28 mm } \phi \text{ bar} = 4\times\frac{\pi}{4}(28)^2 = 2463 \text{ mm}^2$$

$$A_{st}^{lim} = (0.048\, f_{ck}\%)\times bd$$

$$= \frac{0.048\times25}{100}\times350\times650 = 2730 \text{ mm}^2$$

$$A_{sf}^{min} < A_{st}^{provided} < A_{st}^{lim} < A_{st}^{max} \qquad \text{(OK)}$$

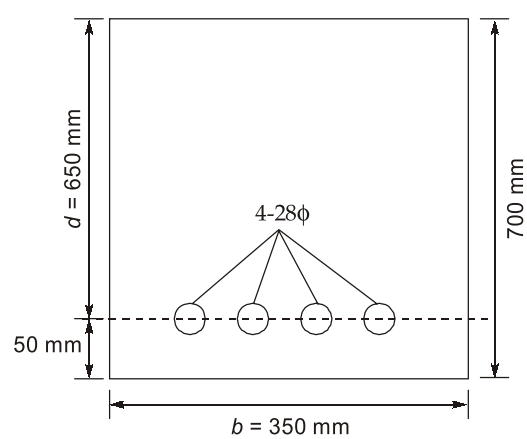

Design details:

4. (b) **Design a reinforced concrete footing of uniform thickness for reinforced concrete column of 550 mm × 550 mm which is subjected to axial load of 2100 kN at service state. Allowable bearing capacity is 125 kN/m². Design by limit-state method and draw the details.**

[10 Marks]

Sol: Design of RC footing:

Size of foundation: While deciding the size of footing are work with service load.

⇒ load from column = 2100 kN

Safe bearing capacity of soil, SBC = 125 kN/m²

Assuming self weight of footing and backfill as 10% of working load.

$$\text{Area required for footing} = \left(\frac{P+0.1P}{SBC}\right) = \frac{2100+0.1\times2100}{125} - 18.48 \text{ m}^2$$

$$\text{Adopting square footing, } B = \sqrt{18.48} = 4.29 \text{ m} \simeq (4.5 \text{ m})$$

Adopt footing size of (4.5 m × 4.5 m)

final area = (4.5 × 4.5) = 20.25 m^2

$$\text{Net soil pressure, } \omega_0 = \frac{P+0.1P}{A_{\text{provided}}} = \frac{2100(1+0.1)}{(4.5\times4.5)} = 114.074 \text{ kN/m}^2 < \text{(SBC) (O.K.)}$$

For designing the foundation slab, we will work with the factored load.

Factored net soil pressure, ω_u = 1.5 × 114.074 = 171.111 kN/m^2

Calculation of depth of footing: Depth of footing slab is generally governed by shear. However will also check the depth obtained from shear considerable for safe in bending.

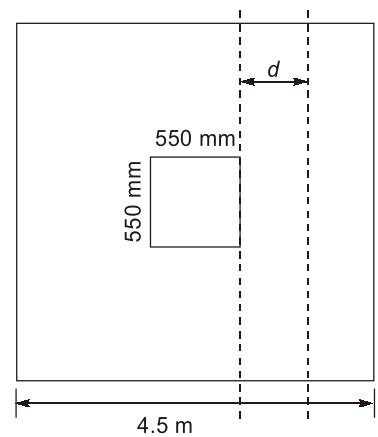

Case 1: For one way shear: Critical section will be at a distance '*d*' from face of column.

$$\text{One way shear stress} = \frac{w_u\left(\frac{l-a}{2}-d\right)}{1\times d}$$

$$\tau_v = \frac{171.111\left(\frac{4.5-0.55}{2}-d\right)}{1\times d}$$

Assuming τ_c for minimum %age of steel (0.15%)

τ_c = 0.28 N/mm^2

= 0.28 × 10^3 kN/m^2

Assuming k = 1,

For safety in shear,

$$\tau_V < k\tau_C$$

$$\frac{171.111\left(\frac{4.5-0.55}{2}-d\right)}{1\times d} < 0.28\times10^3$$

$$d > 0.749 \text{ m}$$

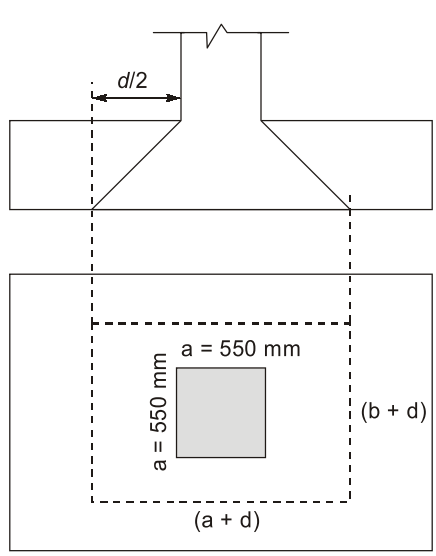

Case 2: For two way shear,

Critical section for two way shear is at a distance d/2 from the face of column.

$$(\tau_v)_{\text{punching}} = \frac{w_u\left[B^2-(a+d)^2\right]}{2[2(a+d)\times d]} = \frac{171.111\left[4.5^2-(0.55+d)^2\right]}{4(0.55+d)\times d}$$

For safety,

$$(\tau_v)\text{punching} < k_\beta\sqrt{f_{ck}}\,(0.25)$$

$$k_\beta = \min\begin{cases}0.5 + b/a = 1.5\\ 1\end{cases} = 1$$

$$\frac{171.111\left(4.5^2 - (0.55+d)^2\right)}{4\times(0.55+d)\times d} < 0.25\sqrt{20}\times10^3$$

Assuming M20, Fe415

$$d > 0.618\text{ m}$$

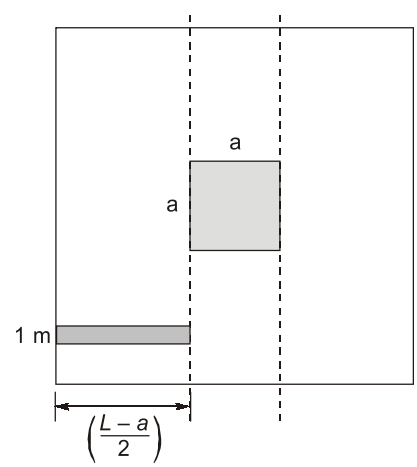

Case 3: For maximum bending moment:

Critical section for bending is at the face of column

$$\text{BM}_{max} = \frac{w_u\left(\frac{l-a}{2}\right)^2}{2} = \frac{171.111\left(\frac{4.5-0.55}{2}\right)^2}{2} = 333.72\text{ kNm}$$

Assume $\text{BM}_{max} = M_{u,\,\text{lim}}$

$$333.72\times10^6 < 0.36\, f_{ck}\, x_{u,\text{lim}}\, b(\text{d} - 0.42\, x_{\text{u, lim}})$$

$$333.72\times10^6 < 0.36\times20\times0.48\times d\times1000\,(d - 0.42\times0.48\times d)$$

$$d > 347.77\text{ mm}$$

$$> 0.347\text{ m}$$

Thus, according to following three criteria, uniform depth of the footing should be provided = 760 mm with 40 mm effective cover.

Total depth of footing = 760 + 40 = 800 mm

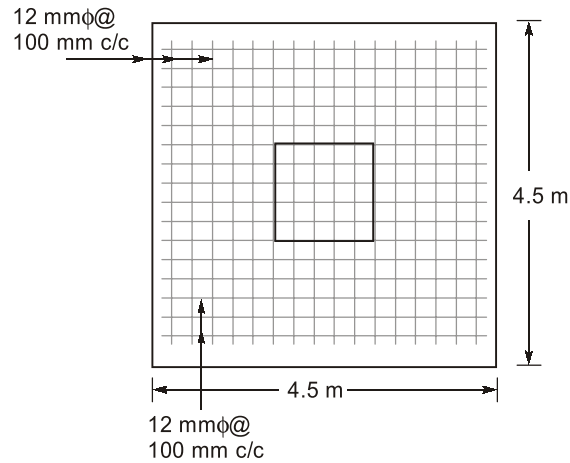

R/F → Reinforcement provided

$$A_{st} = \frac{0.5 f_{ck} bd}{fy}\left[1 - \sqrt{1 - \frac{4.6BM_u}{f_{ck}bd^2}}\right]$$

$$= \frac{0.5\times20\times1000\times760}{415}\left[1 - \sqrt{1 - \frac{4.6\times333.72\times10^6}{20\times1000\times760^2}}\right] = 1260.153\text{ mm}^2$$

Number of 12 mm ϕ bar

$$n = \frac{1260.153}{\pi/4(12)^2} = 11.14 \simeq 12\text{ no.s}$$

$$\text{Spacing} = \frac{1000\times\frac{\pi}{4}(12)^2}{1260.153} = 89.78\text{ mm}$$

Provide 12 mm ϕ bar @100 mm c/c.

$$(A_{st})_{min} = \frac{0.12}{100} \times 1000 \times 800 = 960 \text{ mm}^2$$

$$(A_{st})_{req.} > (A_{st})_{min.} \qquad \text{(O.K.)}$$

5.

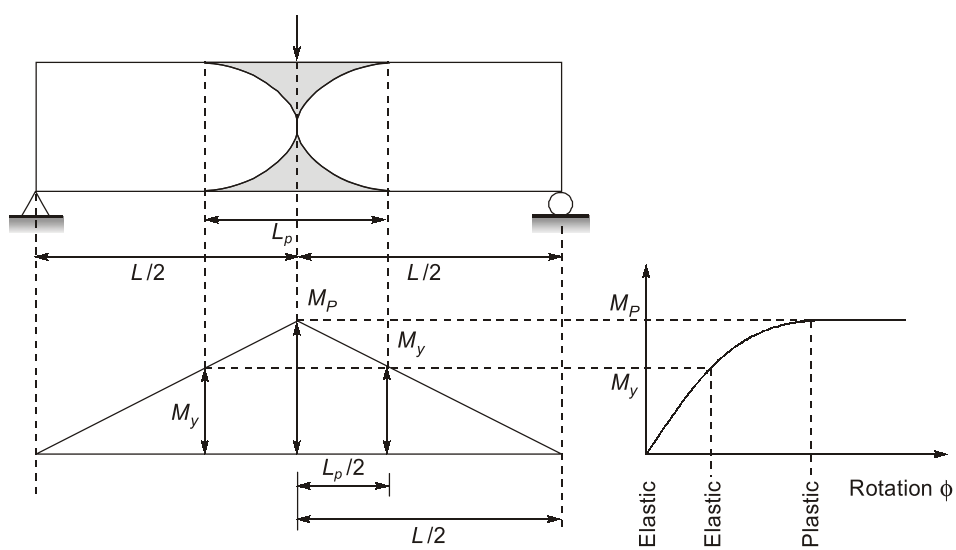

(a) **Find the plastic hinge length and draw the shape of elastic-plastic zone for a rectangular simply-supported beam of span *l* subjected to concentrated load at midspan.**

[10 Marks]

Sol: Plastic hinge length for a simply supported beam with concentrated load at mid point:

The value of moment at section adjacent to the yield zone for a certain length is more then the yield moment. This little length is called as hinge length.

This hinge length depends on the loading type and geometry of the cross-section.

Now, from similar triangle

$$\frac{M_p}{L/2} = \frac{M_y}{\left(\frac{L - L_p}{2}\right)}$$

$$\frac{M_p}{M_y} = \frac{L}{L - L_p}$$

$$S = \frac{1}{(1 - L_p/L)}$$

$$1 - \frac{L_p}{L} = \frac{1}{S}$$

$$L_p = L(1 - 1/S)$$

For rectangular section of beam, shape factor, $S = 1.5$

$$\therefore \quad L_p = L\left(1 - \frac{1}{1.5}\right)$$

$$L_p = \frac{L}{3}$$

Hence, plastic hinge length for a simply supported rectangular beam subjected to concentrated load at mid-span = $L/3$.

5. (b) **A uniform beam of plastic moment capacity M_p and span l is fixed at one end and simply supported at the other end is subjected to u.d.l. w per unit length. Find the location of intermediate hinge and ultimate load.**

[10 Marks]

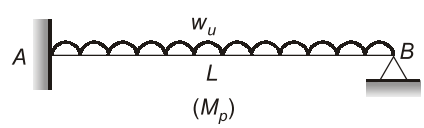

Sol: Given,

Let us find it by using kinematic method:

$$D_s = 1$$

Number of plastic hinges required for collapse = $D_s + 1 = 2$

Possible location of plastic hinges = A, (in between AB)

$$\therefore \quad N = 2$$

Number of independent mechanism = $N - P_s = 2 - 1 = 1$

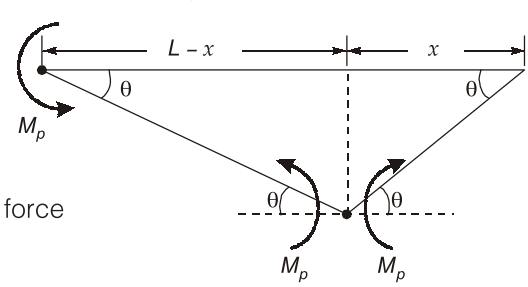

Mechanism 1:

Plastic hinges formed at A and in between A and B at a distance 'x' from B,

$$x\phi = (L - x)\theta$$

$$\phi = \left(\frac{L - x}{x}\right)\theta$$

By the principle of virtual work

Workdone by external force = Work done by internal force

$$w_u\left[\frac{1}{2} \times L \times x\phi\right] = 2M_p\theta + M_p\phi$$

$$w_u\left[\frac{Lx}{2}\left(\frac{L - x}{x}\right)\theta\right] = 2M_p\theta + M_p \times \left(\frac{L - x}{x}\right)\theta$$

$$w_u\left[\frac{L(L-x)}{2}\right] = 2M_p + M_p\frac{L-x}{x}$$

$$w_u = \frac{M_p\left(\frac{2x+L-x}{x}\right)\times 2}{L(L-x)} = \frac{2M_p(L+x)}{x(L-x)L}$$

For w_u to be minimum

$$\frac{dw_u}{dx} = 0$$

$$\frac{x(L-x)-(L+x)\{L-2x\}}{\{x(L-x)\}^2} = 0$$

$$xL - x^2 - \{L^2 - 2xL + xL - 2x^2\} = 0$$

$$xL - x^2 - L^2 + Lx + 2x^2 = 0$$

$$x^2 + 2Lx - L^2 = 0$$

$$x = \frac{-2L \pm \sqrt{4L^2+4L^2}}{2\times 1} = \frac{-2L \pm 2\sqrt{2L}}{2}$$

Taking +ve sign, $x = (\sqrt{2}-1)L$

$$x = 0.414\,L$$

Hence, plastic hinge will formed at a distance 0.414L from the propped end.

Now, collapse/ultimate load, $w_u = \dfrac{2M_p(L+0.414L)}{0.414L(L-0.414L)L}$

$$w_u = 11.656\,\frac{M_p}{L^2}$$

Section - C

6. (a) From engineering point of view, explain the properties of clay minerals.

[10 Marks]

Sol: The clay minerals are hydrous aluminium silicate with other metallic ions in a sheet like structure. They are very small in size, very flaky in shape and thus have considerable surface area. These clay minerals are evolved mainly from the chemical weathering of certain rock minerals.

Clayey soils are made of three basic minerals:

Clay mineral	Grain size	Base exchange capacity	I_p	Dry strength	Active tip
Montmorilonite	Min	Largest	Max.	Max.	Largest
Illite	Intermediate	Intermediate	Intermediate	Intermediate	Intermediate
Kaolinite	Max.	Least	Min	Min	Least

6. (b) In a triaxial test on a saturated clay, the sample was consolidated under a cell pressure of 160 kN/m^2. After consolidation, the cell pressure was increased to 350 kN/m^2 and the sample was failed under undrained condition. If the shear strength parameters of the soil are C' = 15.2 kN/m^2, ϕ' = 26°, B = 1.0 and A = 0.27, determine the effective major and minor principal stresses at the time of failure of the sample.

[10 Marks]